9- 2 y = A sin (bx + c)

Name _____

1.

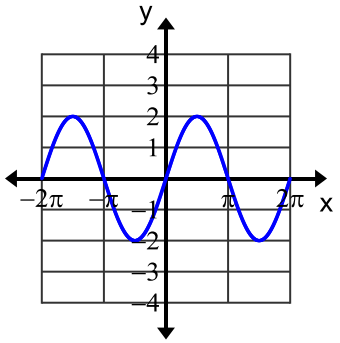

2.

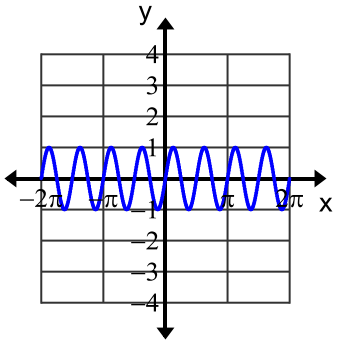

3.

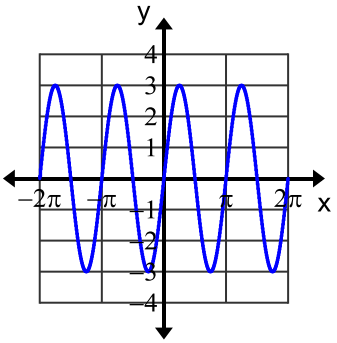

4.

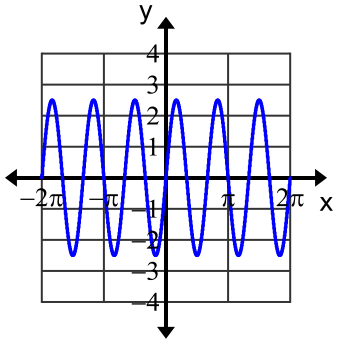

5.

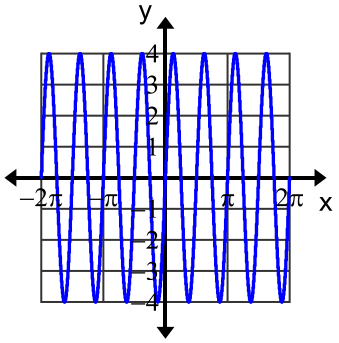

6.

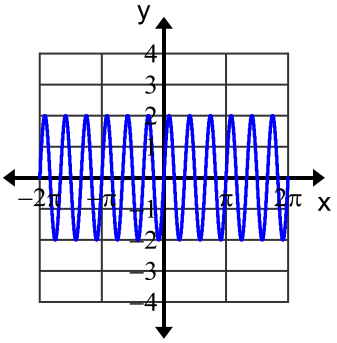

7.

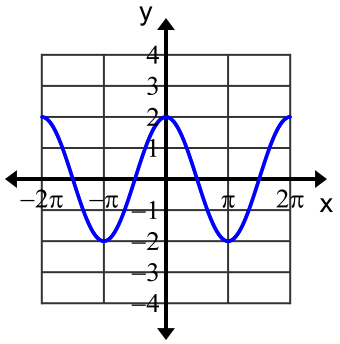

8.

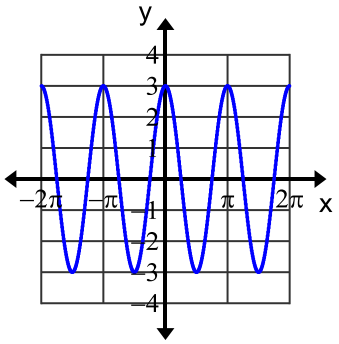

9.

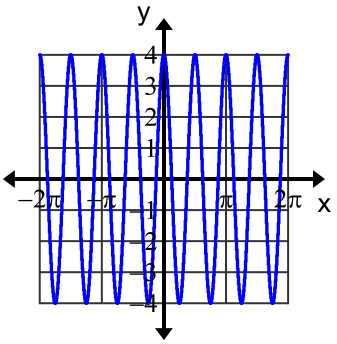

Give the equation of each graph above. There have been no phase shifts.

Graph 1 = _____ Graph 2 = _____ Graph 3 = _____

Graph 4 = _____ Graph 5 = _____ Graph 6 = _____

Graph 7 = _____ Graph 8 = _____ Graph 9 = _____