5-2 Relationship between Side length and Angle measurement

Name _____

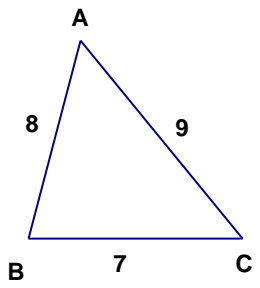

Figure 1

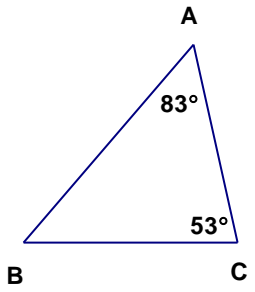

Figure 2

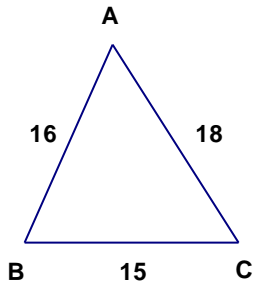

Figure 3

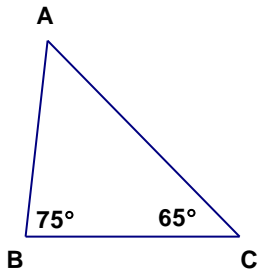

Figure 4

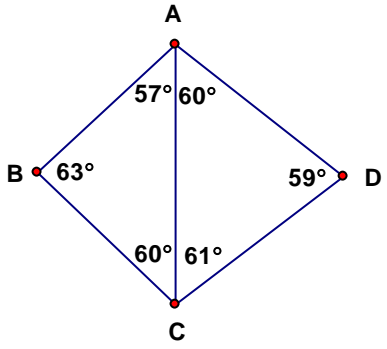

Figure 5

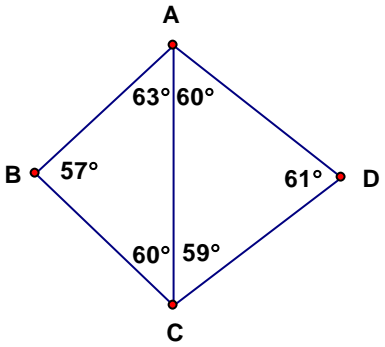

Figure 6

_____ 1. Which angle is the largest angle in figure 1 above?

_____ 2. Which side is the longest side in figure 2 above?

_____ 3. Which angle is the largest angle in figure 3 above?

_____ 4. Which side is the longest side in figure 4 above?

_____ 5. Which angle is the smallest angle in figure 1 above?

_____ 6. Which side is the smallest side in figure 2 above?

_____ 7. Which angle is the smallest angle in figure 3 above?

_____ 8. Which side is the smallest side in figure 4 above?

_____ 9. Which side is the longest side in figure 5 above?

_____ 10. Which side is the longest side in figure 6 above?

_____ 11. In ΔRST $\angle R = x+10$, $\angle S = x+5$, and $\angle T = 3x-35$. Choose the list of sides of ΔRST that are ordered correctly from longest to shortest.

A. $\overline{TR}, \overline{RS}, \overline{ST}$ B. $\overline{ST}, \overline{RS}, \overline{TR}$ C. $\overline{RS}, \overline{ST}, \overline{TR}$ D. $\overline{ST}, \overline{TR}, \overline{RS}$

_____ 12. In ΔRST $\angle R = 4x+20$, $\angle S = 5x$, and $\angle T = x+60$. Choose the list of sides of ΔRST that are ordered correctly from longest to shortest.

A. $\overline{TR}, \overline{RS}, \overline{ST}$ B. $\overline{ST}, \overline{RS}, \overline{TR}$ C. $\overline{RS}, \overline{ST}, \overline{TR}$ D. $\overline{ST}, \overline{TR}, \overline{RS}$

_____ 13. In ΔRST $\angle R = 60$, $\angle S = 2x+40$, and $\angle T = x+20$. Choose the list of sides of ΔRST that are ordered correctly from longest to shortest.

A. $\overline{TR}, \overline{ST}, \overline{RS}$ B. $\overline{ST}, \overline{RS}, \overline{TR}$ C. $\overline{RS}, \overline{ST}, \overline{TR}$ D. $\overline{ST}, \overline{TR}, \overline{RS}$

_____ 14. In ΔRST $\angle R = 6x+30$, $\angle S = 15x-5$, and $\angle T = x+45$. Choose the list of sides of ΔRST that are ordered correctly from longest to shortest.

A. $\overline{TR}, \overline{ST}, \overline{RS}$ B. $\overline{ST}, \overline{RS}, \overline{TR}$ C. $\overline{RS}, \overline{ST}, \overline{TR}$ D. $\overline{ST}, \overline{TR}, \overline{RS}$

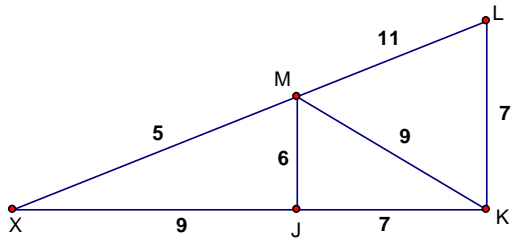

Consider the figure below. Write an inequality (>, <) relating the two angles.
Figure is not drawn to scale and the measurements are not mathematically true.

15. $\angle JMK$ _____ $\angle MJX$ 16. $\angle MKJ$ _____ $\angle MKL$

17. In ΔABC $\angle A = 4x$, $\angle B = 3x-15$, and $\angle C = 4x+30$.
Determine the longest and shortest side of ΔABC.

Largest = _____ Shortest = _____

18. In ΔABC A = (0, 4), B = (2, -3), and C = (3, 1).
Determine which angle is largest and which is smallest.

Largest = _____ Smallest = _____