10-1 Area of multiple shapes

Name: _____ Time› Start: _____ Finish: _____ Total Time = _____

Give the area of each figure below. Find the area of the shaded region for #3, 5-8, 10

Figure 1

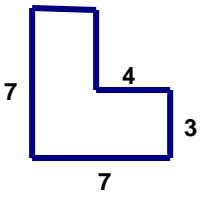

Figure 2

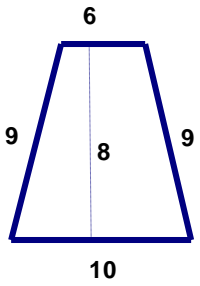

Figure 3

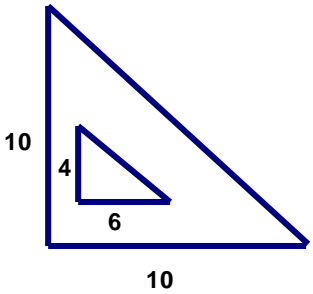

Figure 4

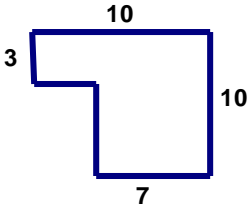

Figure 5

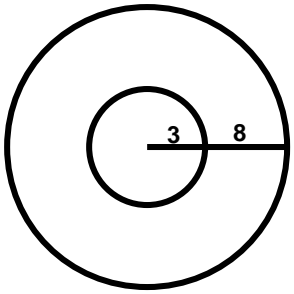

Figure 6

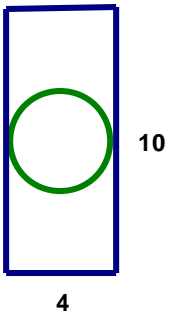

Figure 7

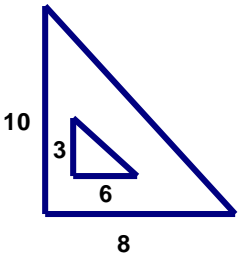

Figure 8

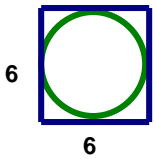

Figure 9

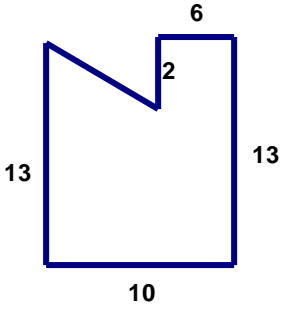

Figure 10

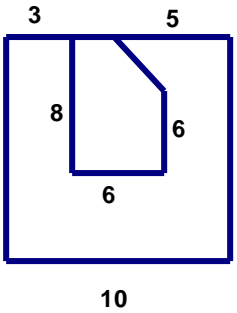

Figure 11

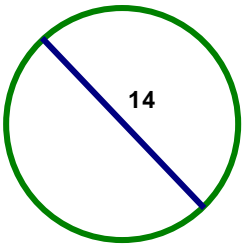

Figure 12

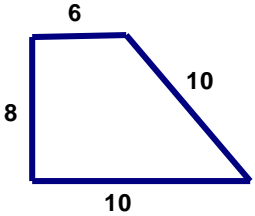

Figure 1 = _____ Figure 2 = _____ Figure 3 = _____ Figure 4 = _____

Figure 5 = _____ Figure 6 = _____ Figure 7 = _____ Figure 8 = _____

Figure 9 = _____ Figure 10 = _____ Figure 11 = _____ Figure 12 = _____